Daffodil International School

**Practice Sheet of 1st Evaluation Test- 2022**
**Subject: Science**

1. Write the names of 10 body parts:

| | |
|---|---|
| | |
| | |
| | |
| | |
| | |

2. Write 5 sense organs name:

| | |
|---|---|
| | |
| | |
| | |

3. Write the names of 5 flowers and 5 fruits:

| **Flowers name** | **Fruits name** |
|---|---|
| | |
| | |
| | |
| | |
| | |

4. Write 5 living and 5 non –living things from this picture:

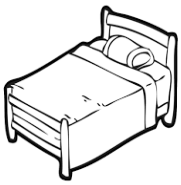
bed

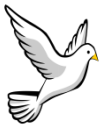
bird

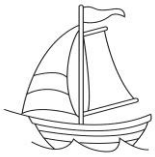
boat

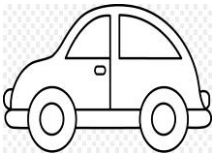
car

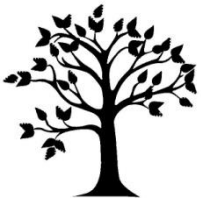
tree

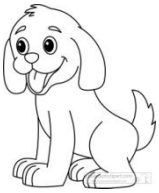
dog

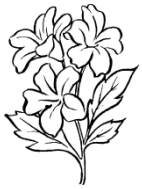
flower

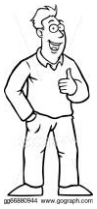
man

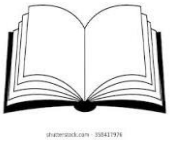
book

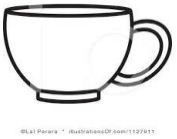
cup

| Living – things | Non – living things |
|---|---|
| | |
| | |
| | |
| | |
| | |

5. Write 5 growing and 5 non-growing things:

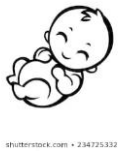


baby

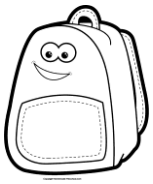

bag

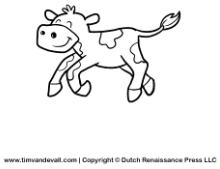


calf

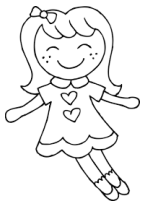

doll

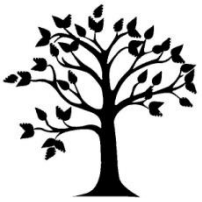

tree

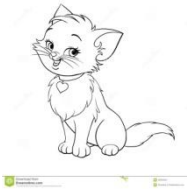

kitten

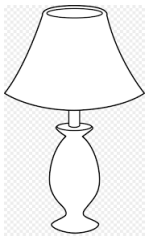

lamp

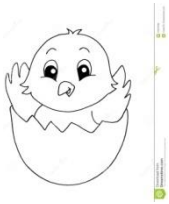

chick

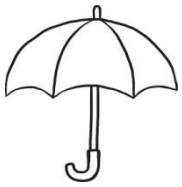

umbrella

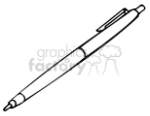

pen

| Growing – things | Non – growing things |
|---|---|
| | |
| | |
| | |
| | |
| | |